WILMINGTON

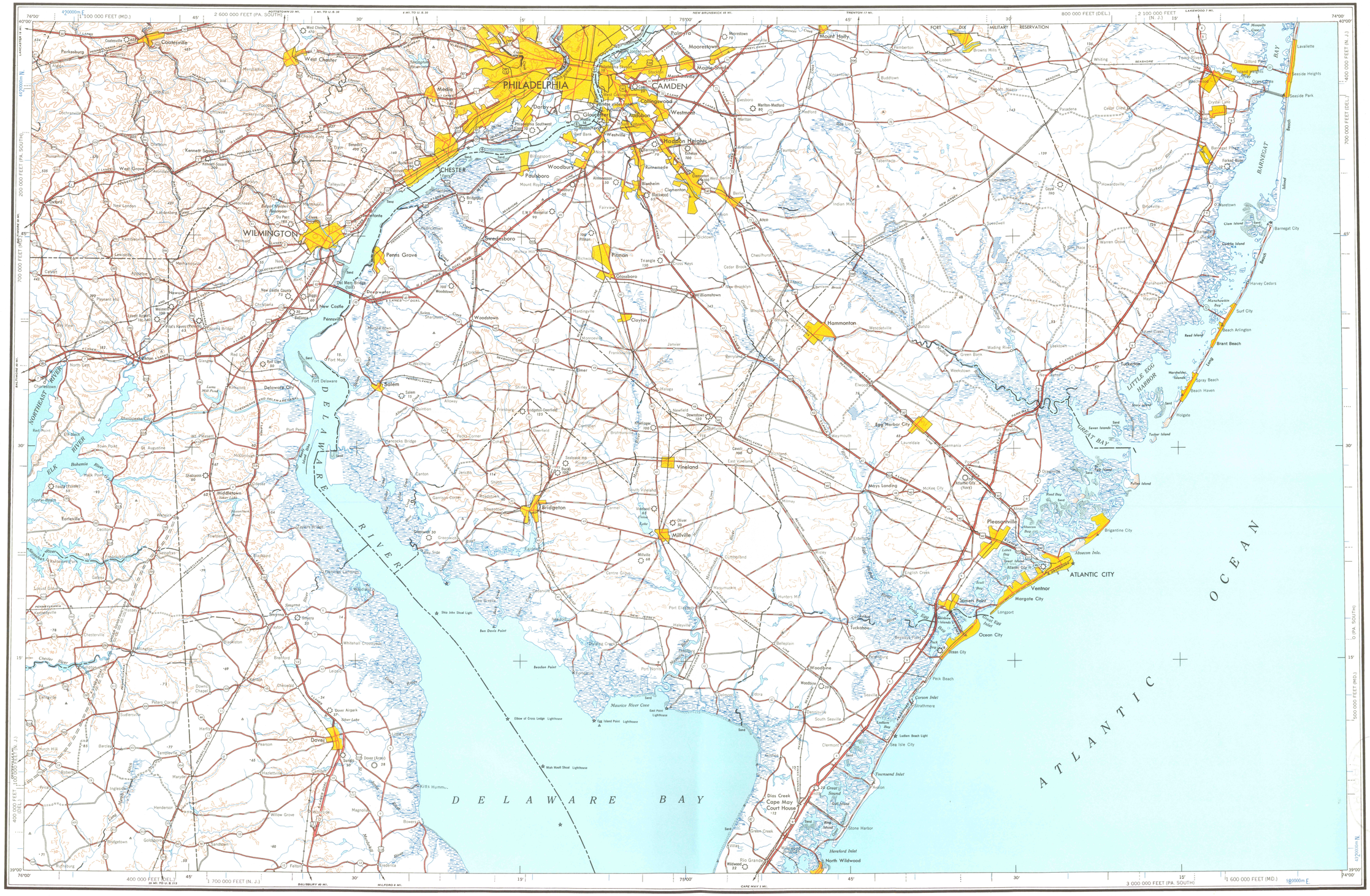

Prepared under the direction of the Chief of Engineers by the Army Map Service (AM), Corps of Engineers, Department of the Army, Washington, D. C. Compiled in 1946 from United States Quadrangles, 1:25,000, 1:31,680 and 1:62,500, Corps of Engineers and U. S. Geological Survey, 1919-45; USC&GS Charts, 1936-44; Airman's Guide, Civil Aeronautics Authority, 1946. Minor metric detail partially revised from aerial photography dated 1943. Road data verified by state authorities. Control by U. S. Coast and Geodetic Survey. Major roads and Universal Transverse Mercator Grid values revised by AMS, 1954.

100,000-foot grids based on Delaware coordinate system, Maryland coordinate system, New Jersey coordinate system, and Pennsylvania coordinate system, south zone.

10,000-meter Universal Transverse Mercator grid ticks, zone 18 shown in blue.

Scale 1:250,000

5 0 5 10 15 20 25 Miles

5 0 5 10 15 20 25 30 35 Kilometers

5000 0 5000 10000 15000 20000 25000 30000 35000 Yards

CONTOUR INTERVAL 100 FEET, WITH AUXILIARY CONTOURS AT 50 FOOT INTERVALS
DATUM IS MEAN SEA LEVEL

TRANSVERSE MERCATOR PROJECTION
1927 NORTH AMERICAN DATUM

1955 MAGNETIC DECLINATION FOR THIS SHEET VARIES FROM 8°15' WESTERLY FOR THE CENTER OF THE WEST EDGE TO 10°15' WESTERLY FOR THE CENTER OF THE EAST EDGE. MEAN ANNUAL CHANGE IS NEGLIGIBLE.

INTERIOR—GEOLOGICAL SURVEY, WASHINGTON, D. C.—1959-NS
MR 5037

United States. Topo. 1:250,000.
sheet Wilmington, 1959 B.
cop. 1.

LEGEND
ROAD DATA 1947

POPULATED PLACES
- Small; Large built-up area — BOSTON
- 500,000 or over — RICHMOND
- 100,000 to 500,000 — ALEXANDRIA
- 25,000 to 100,000 — Marion
- 5,000 to 25,000 — Old Dominion
- 1,000 to 5,000 — Stowell
- 1,000 or less

Hard surface, heavy duty road, more than two lanes wide — 3 LANES 4 LANES
Hard surface, heavy duty road, two lanes wide
Hard surface, medium duty road, more than two lanes wide — 3 LANES 4 LANES
Hard surface, medium duty road, two lanes wide
Loose surface, graded and drained road
Dirt road; Trail
Route markers: Federal; State — 130 — 15

RAILROADS: Standard gauge; Narrow gauge; Single track; Multiple track
Woods-brushwood
Mine

BOUNDARIES: International; State; County; Park and reservation
Horizontal control point
Spot elevation in feet — 121
Principal navigation light
Military airfield
Municipal or commercial airfield
Auxiliary airfield
Seaplane base
Seaplane anchorage
Falls; Rapids
Intermittent stream
Swamp, marsh
Reef; Limit of danger line
Rocks awash; Wharf, pier
Foreshore flats

INDEX TO BOUNDARIES

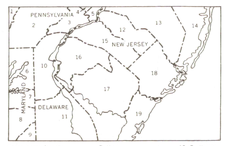

Pennsylvania Counties
1. Lancaster
2. Chester
3. Delaware
4. Montgomery
5. Philadelphia

Maryland Counties
6. Cecil
7. Kent
8. Queen Annes
9. Caroline

Delaware Counties
10. New Castle
11. Kent

New Jersey Counties
12. Camden
13. Burlington
14. Ocean
15. Gloucester
16. Salem
17. Cumberland
18. Atlantic
19. Cape May

LOCATION DIAGRAM FOR NJ 18-2

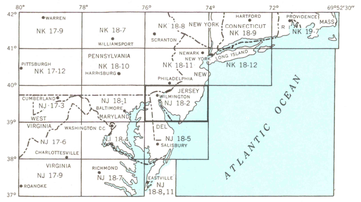

COVERAGE DIAGRAM

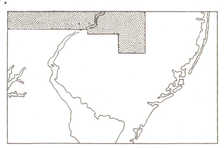

COMPILATION METHODS

Photo-planimetric — Photo-planimetric — Map

A. Large scale topographic maps, 1919-1945, reliability good. Date of aerial photography: 1943.

FOR SALE BY U. S. GEOLOGICAL SURVEY, WASHINGTON 25, D. C.

~~WILMINGTON, UNITED STATES~~